Monster Line-Up

The pupils in Class 3 at Monster High are all different heights.

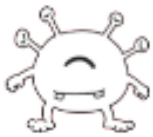	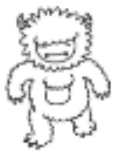	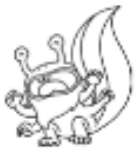	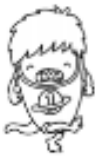	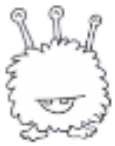	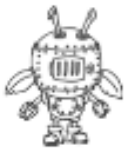
1.1m	2.1m	1.9m	0.9m	0.6m	1.6m

Complete the statements by writing < or > in each box.

0.6m ☐ 1.1m 1.1m ☐ 0.9m 1.9m ☐ 0.6m

2.1m ☐ 1.9m 1.6m ☐ 2.1m 0.9m ☐ 1.6m

Use the clues to work out who's who and write the correct height of each monster in the boxes above. Think about which clues are the most useful starting points.

- Blob is shorter than Grin.
- Grin's height has a 6 in the tenths column.
- Bugz is the tallest.
- Grue is taller than Grin.
- Warp is exactly 1m shorter than Bugz.
- Fuzz is shorter than everyone.

Class 4 at Monster High have measured themselves more accurately.

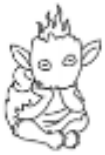	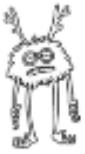	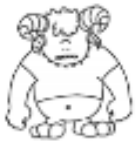	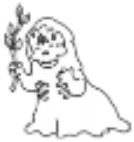	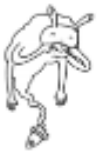	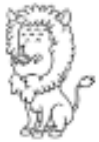
2.18m	1.50m	1.05m	1.76m	1.18m	1.97m

Complete the statements by writing < or > in each box.

1.97m ☐ 1.32m 1.50m ☐ 1.76m 1.50m ☐ 1.05m

1.18m ☐ 1.05m 1.97m ☐ 1.18m 1.76m ☐ 1.32m

Use the clues to work out who's who and write the correct of each monster in the boxes above. Think about which clues are the most useful starting points.

- Croc is the shortest.
- Ooze's height has a 7 in the tenths column.
- Octo's height has a 7 in the hundredths column.
- Fizz is 1m taller than Glob.
- Ooze is taller than Tangle.

Would You Rather...?

Calculate the amount each choice and then select the largest amount.
Use fraction bars or calculations to help you to work out your answers.

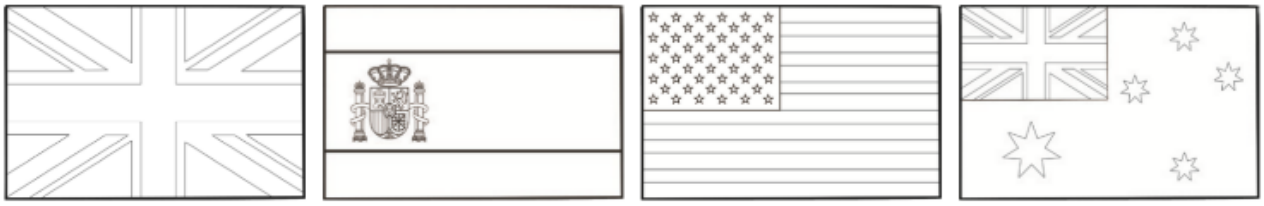

1. Would you rather...?	$\frac{3}{8}$ of £48	$\frac{3}{4}$ of £44	$\frac{5}{9}$ of £45
2. Would you rather...?	$\frac{2}{6}$ of £54	$\frac{3}{7}$ of £49	$\frac{4}{12}$ of £60
3. Would you rather...?	$\frac{5}{6}$ of £72	$\frac{8}{10}$ of £70	$\frac{7}{9}$ of £72
4. Would you rather...?	$\frac{1}{4}$ of £2	$\frac{1}{5}$ of £3	$\frac{1}{10}$ of £5
5. Would you rather...?	$\frac{8}{10}$ of £1	$\frac{3}{4}$ of £1	$\frac{2}{8}$ of £2
6. Would you rather...?	$\frac{1}{2}$ of £5	$\frac{2}{3}$ of £6	$\frac{5}{6}$ of £6
7. Would you rather...?	$\frac{7}{8}$ of £4	$\frac{2}{5}$ of £4	$\frac{2}{3}$ of £4.50
8. Would you rather...?	$\frac{4}{5}$ of £1.50	$\frac{3}{10}$ of £3	$\frac{5}{9}$ of £2.70

£1973	£3947	£4307	£4731

Hari wants to go on holiday with his family. He is comparing the prices of some holidays around the world. What does the digit '7' represent in each price? Write the answer in the box underneath each holiday price.

Explain how you know.

Emil is saving up his pound coins to travel the world. He says, 'the tens digit is half of 10. The ones digit is even. The thousands digit is 2. The tens digit is one more than the ones digit. The hundreds digit is the same as the sum of the thousands and ones digit.' How many pound coins does Emil have?

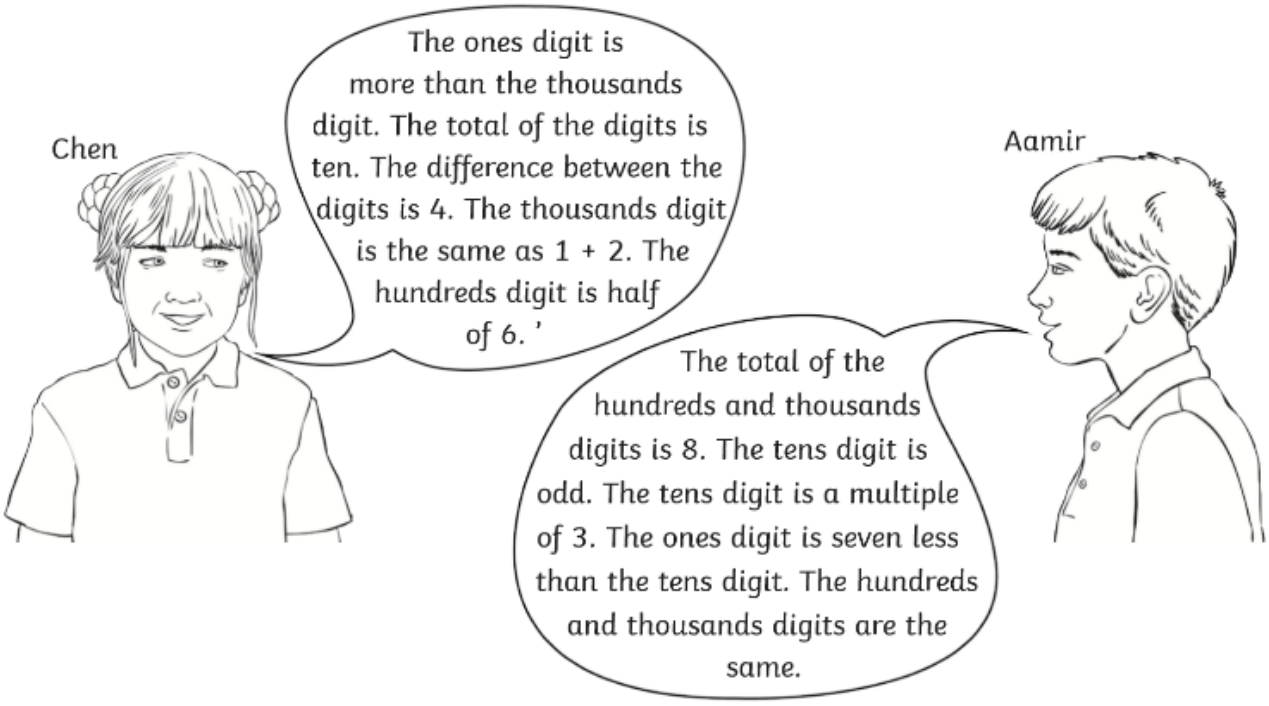

Chen and Aamir have been counting their holiday money. Who has the most amount of money?

Ralph is on holiday and wants to hire a boat for a week. The boat company tells him the hire cost is a four-digit number where the digit sum of the tens and ones digit is 5. It is less 2 thousand. What could the hire cost be?

1) Write the value of the underlined digit. One has been done for you.

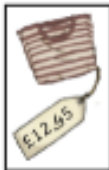	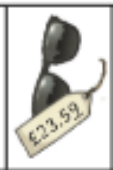	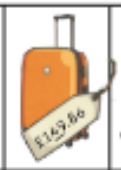	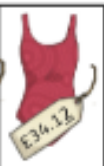	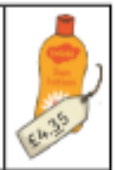
£12.65	£23.59	£169.86	£34.12	£4.35
4 tenths or 0.4				

2)

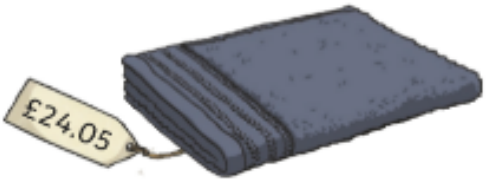

a) Which item's price is represented on this place value grid?

Tens	Ones	Tenths	Hundredths

b) Draw counters on the place value grid to represent the price of the beach towel.

Tens	Ones	Tenths	Hundredths

1) Orla and Wilson have both represented the same number on their place value grids. Orla says that Wilson's grid cannot be correct because he has not placed any counters in the hundreds column. Is she right? How do you know?

Orla

Hundreds	Tens	Ones	Tenths	Hundredths

Wilson

Hundreds	Tens	Ones	Tenths	Hundredths

2) Complete the empty columns in this place value grid so that it shows the same value as Orla's chart.

Hundreds	Tens	Ones	Tenths	Hundredths

This is to be done on paper and put into your books.

The Chamber of Secrets **Illustrations**

Draw your favorite scenes from the story.
On the lines, write a sentence about each picture.

_____

_____

_____

_____

_____

_____

_____

_____

The Chamber of Secrets **Chapters 7-8**

A. Write the words in the blanks.

diagram dungeon feast reluctant spy

_____1. dark scary prison at the bottom of a castle

_____2. a person who steals information

_____3. a sketch, a simple drawing to help explain something

_____4. a big party with lots of food

_____5. hesitant, you don't really want to do something

B. What are three things that happened at Quidditch practice?

_____

_____

_____

C. What are three things they saw at the deathday party?

_____

_____

_____

D. Read the sentences and circle true or false.

True False 1. The Gryffindor team has the best broomsticks.

True False 2. Colin explained the Quidditch rules to Harry.

True False 3. Draco Malfoy is the new Slytherin Seeker.

True False 4. Draco called Hermione a Mudblood.

True False 5. Harry addressed envelopes for Gilderoy Lockhart.

True False 6. Nick invited Harry to his 500th deathday party.

True False 7. Harry had fun at the Halloween feast.

True False 8. Ron and Hermione ate lots of food at the deathday party.

True False 9. There were many ghosts at the deathday party.

This is to be written in your books

The Chamber of Secrets **In The News**

Choose two events from the story. Draw a picture to illustrate each event and write a newspaper article for each event.

Be sure to include important details in your articles. Also, add a headline for each article and a caption under each picture.

Headline:_____

Headline:_____

The Chamber of Secrets **Classes**

At Hogwarts, the students attend several interesting classes. In each class, students learn important things for wizards. For each class listed below, write the name of the professor who teaches the class. Then explain what students can learn in these classes.

1. Transfiguration

Professor:_____

2. Charms

Professor:_____

3. Potions

Professor:_____

4. History of Magic

Professor:_____

5. Defense Against the Dark Arts

Professor:_____

6. Herbology

Professor:_____